# WORKBOOK

http://agb.gymnaslo.cz

| | |
|---|---|
| **Subject:** | **Mathematics** |
| **Student:** | ..... |
| **School year:** | ...../..... |

## Topic: Solid Geometry

**Net of 3D objects**

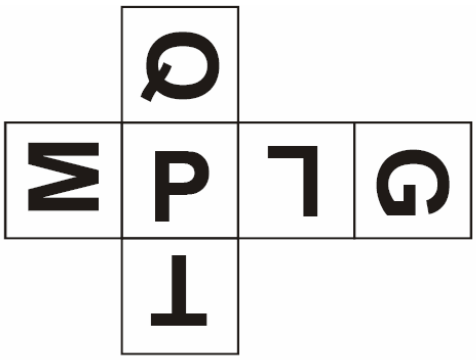

**Př. :** You can see the cube net. Fill the empty sides:

Doplň na jednotlivých obrázcích písmena na prázdné stěny tak, aby krychle měly zadanou síť.

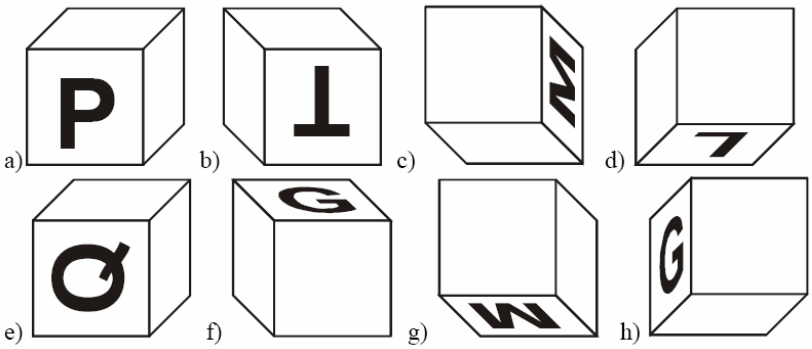

## *Basic topics of solid geometry – fill the table*

| | | |
|---|---|---|
| **cube** | 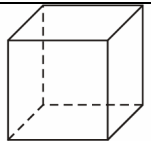 | |
| **Rectangular Cuboid** | 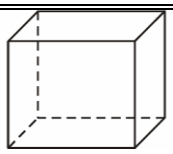 | |
| **Cuboid** | 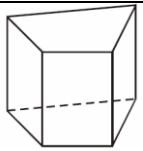 | |
| **Pyramid** | 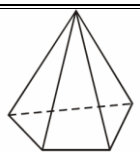 | |
| **Tetrahedron** | 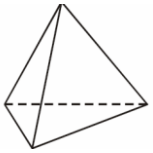 | **Regular Tetrahedron** |
| **Cylinder** | 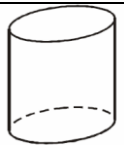 | |
| **cone** | 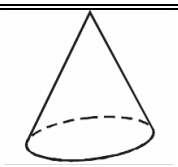 | |

Charakterize **prizm**

***Righ angle n*-gonal prizm** base ……..

other sides ……

| | | |
|---|---|---|
| **prizm** | 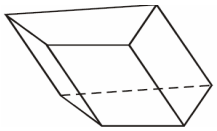 | |